Mesures CM2

1.

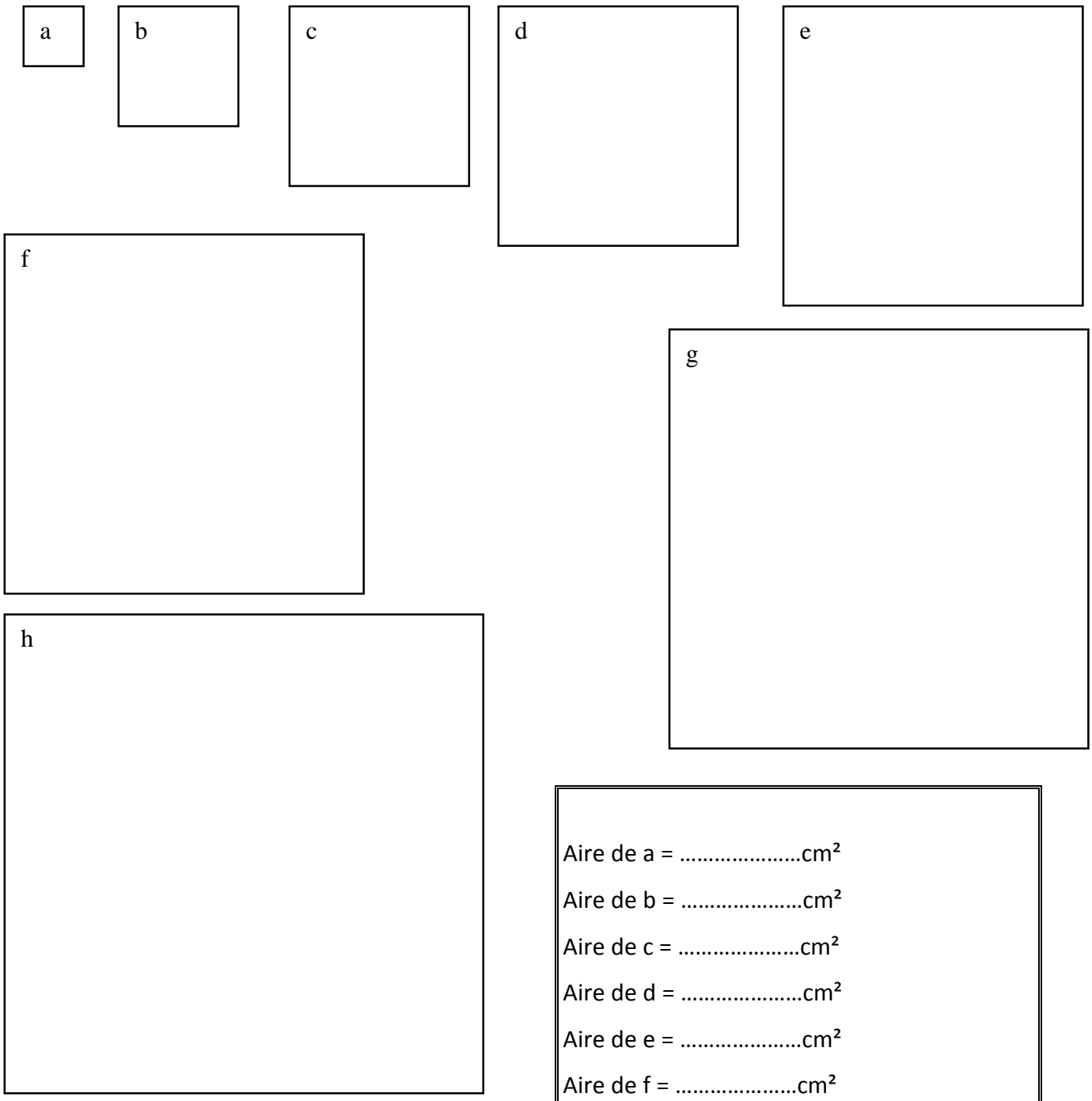

Calcule l'aire de ces carrés. Tu peux quadriller si nécessaire.

Aire de a = ……cm²

Aire de b = ……cm²

Aire de c = ……cm²

Aire de d = ……cm²

Aire de e = ……cm²

Aire de f = ……cm²

Aire de g = ……cm²

Aire de h = ……cm²

2.Compare tes résultats avec la diagonale de ta table de Pythagore.

3.Comment fait-on pour calculer l'aire d'un carré ?

……..

……..

……..